Learning Resources®

LSP 8646-T3

Jahre 3+

Mehr lernen über-

Zahlen

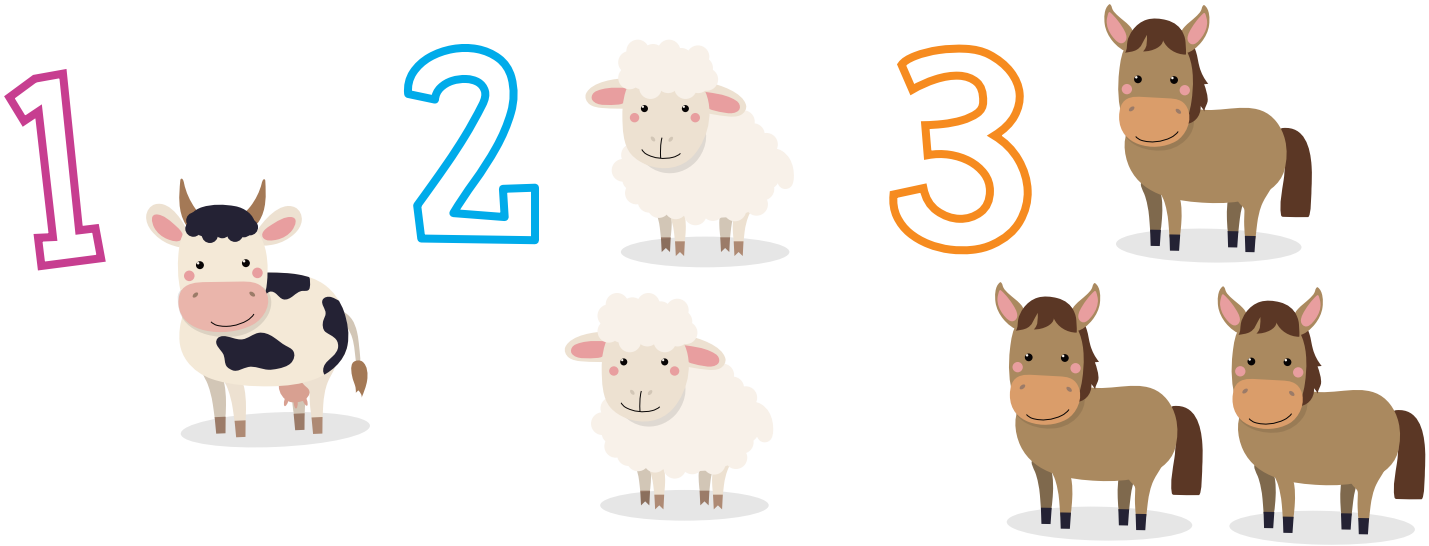

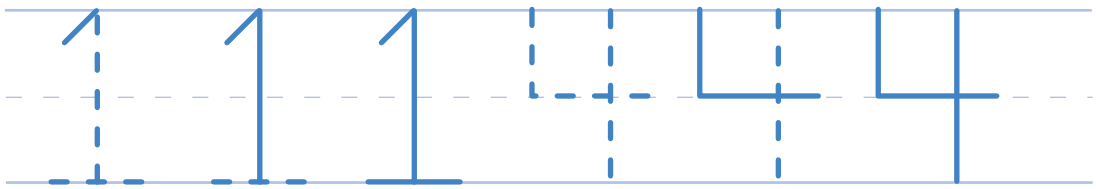

Aktivitätsbuch

Zahlen 1, 2, 3

1 1 1 1

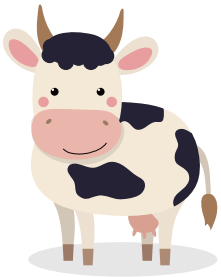

2 2 2

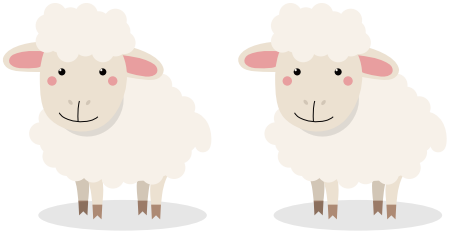

3 3 3 3

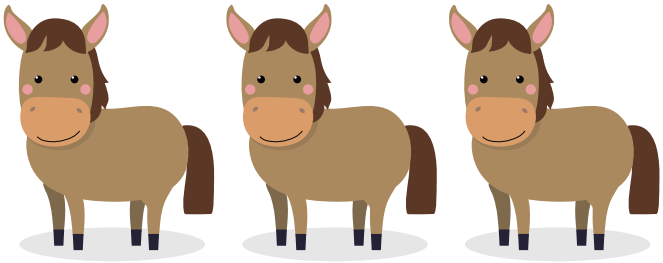

Zahlen 4, 5, 6

4 4 4 4

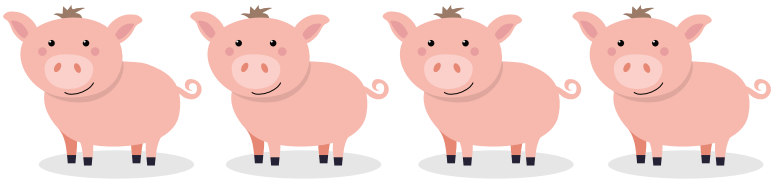

5 5 5 5

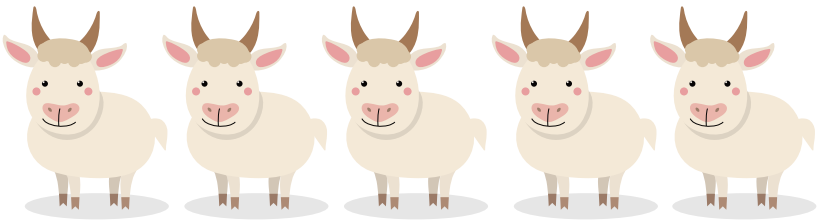

6 6 6

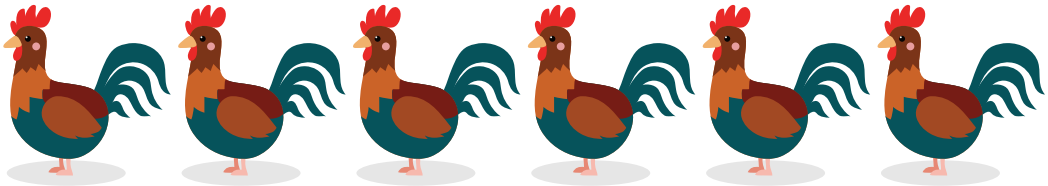

Zahlen 7, 8, 9

7 7 7

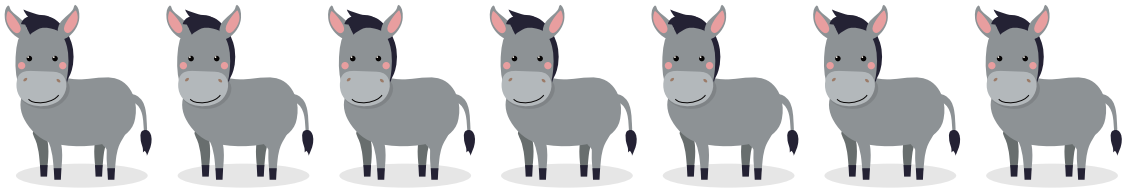

8 8 8

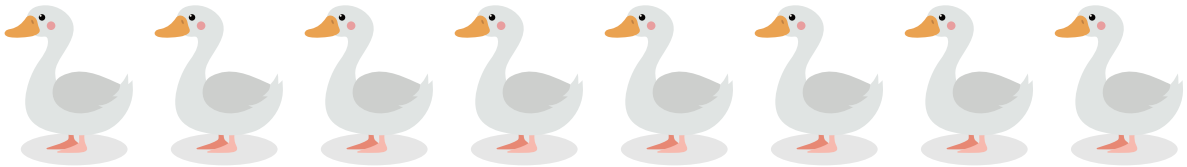

9 9 9

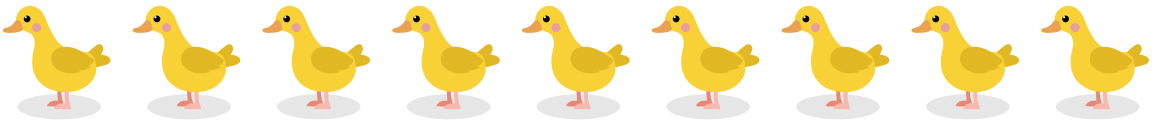

Zahlen 10, 11, 12

10 10 10

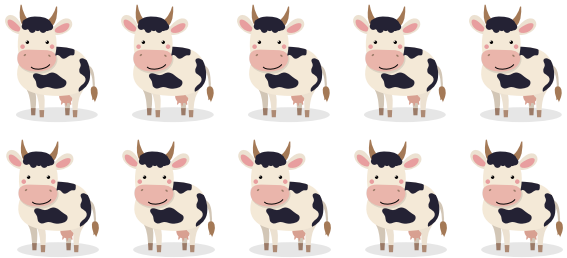

11 11 11

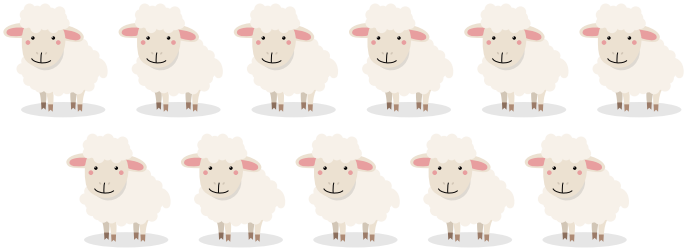

12 12 12

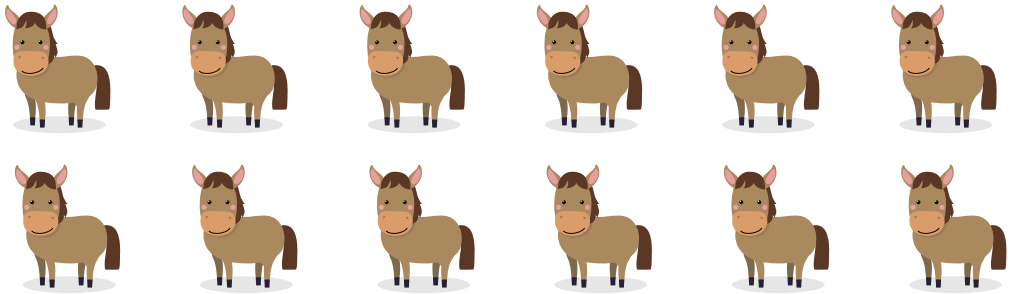

Zahlen 13, 14, 15

13 13 13

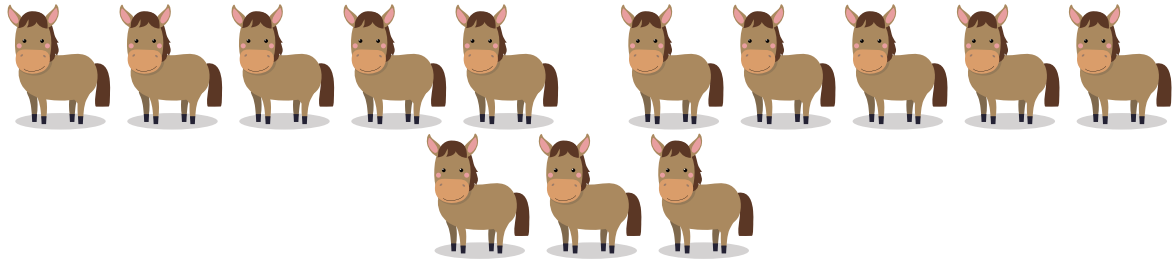

14 14 14

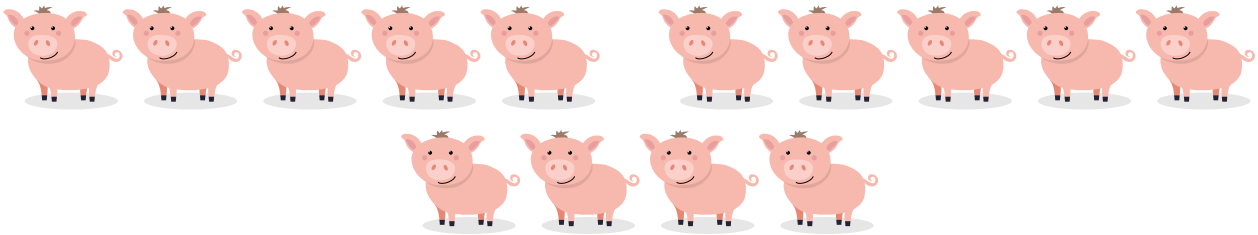

15 15 15

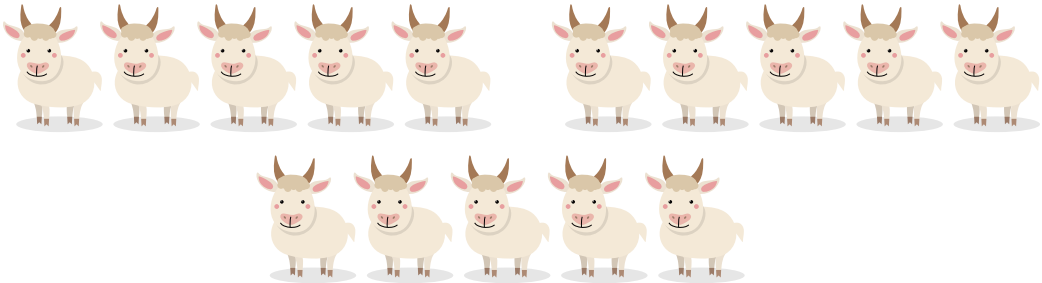

Zahlen 16, 17, 18

16 16 16

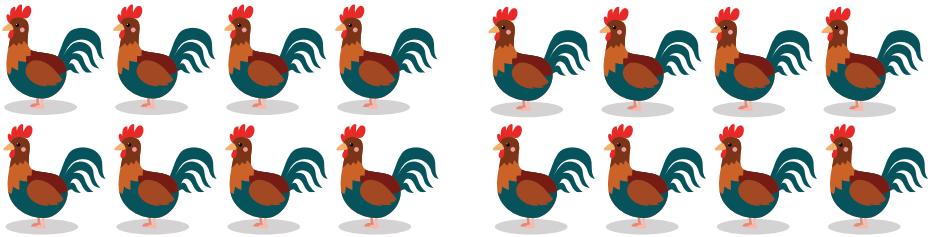

17 17 17

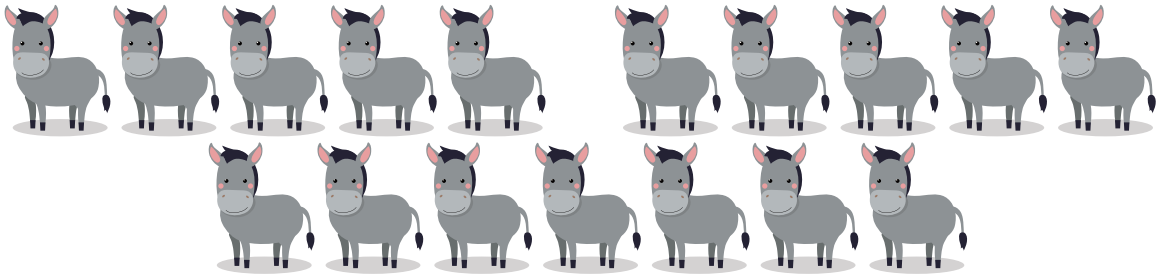

18 18 18

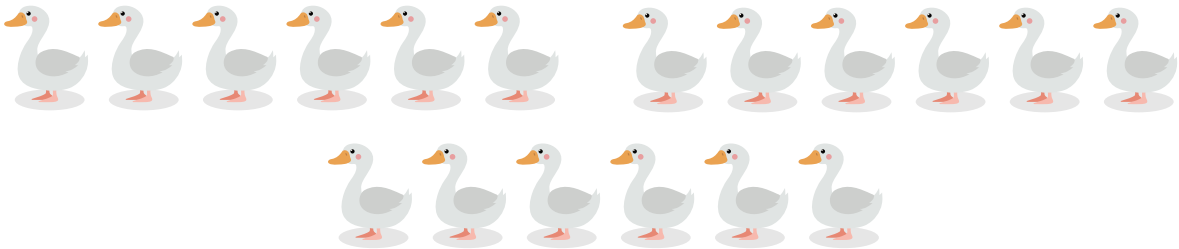

Zahlen 19-20

19 19 19

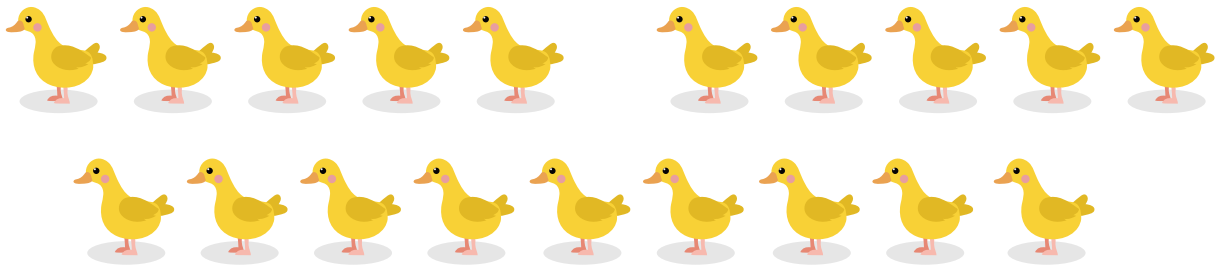

20 20 20

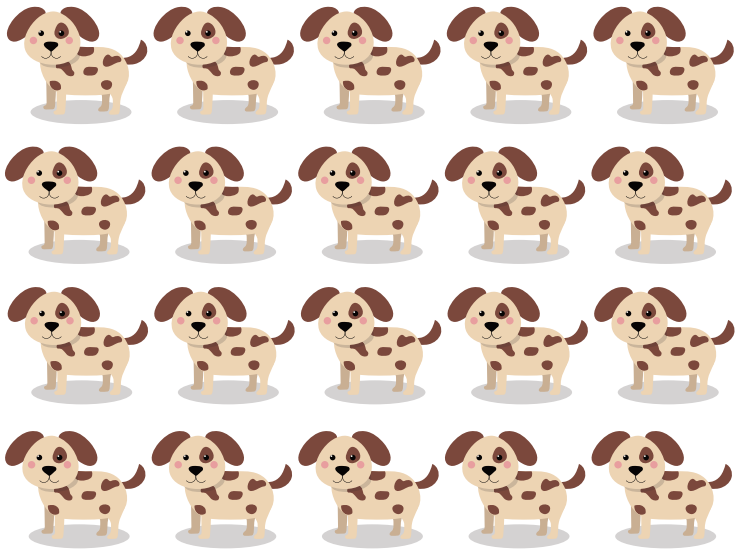

Tiere auf dem Bauernhof

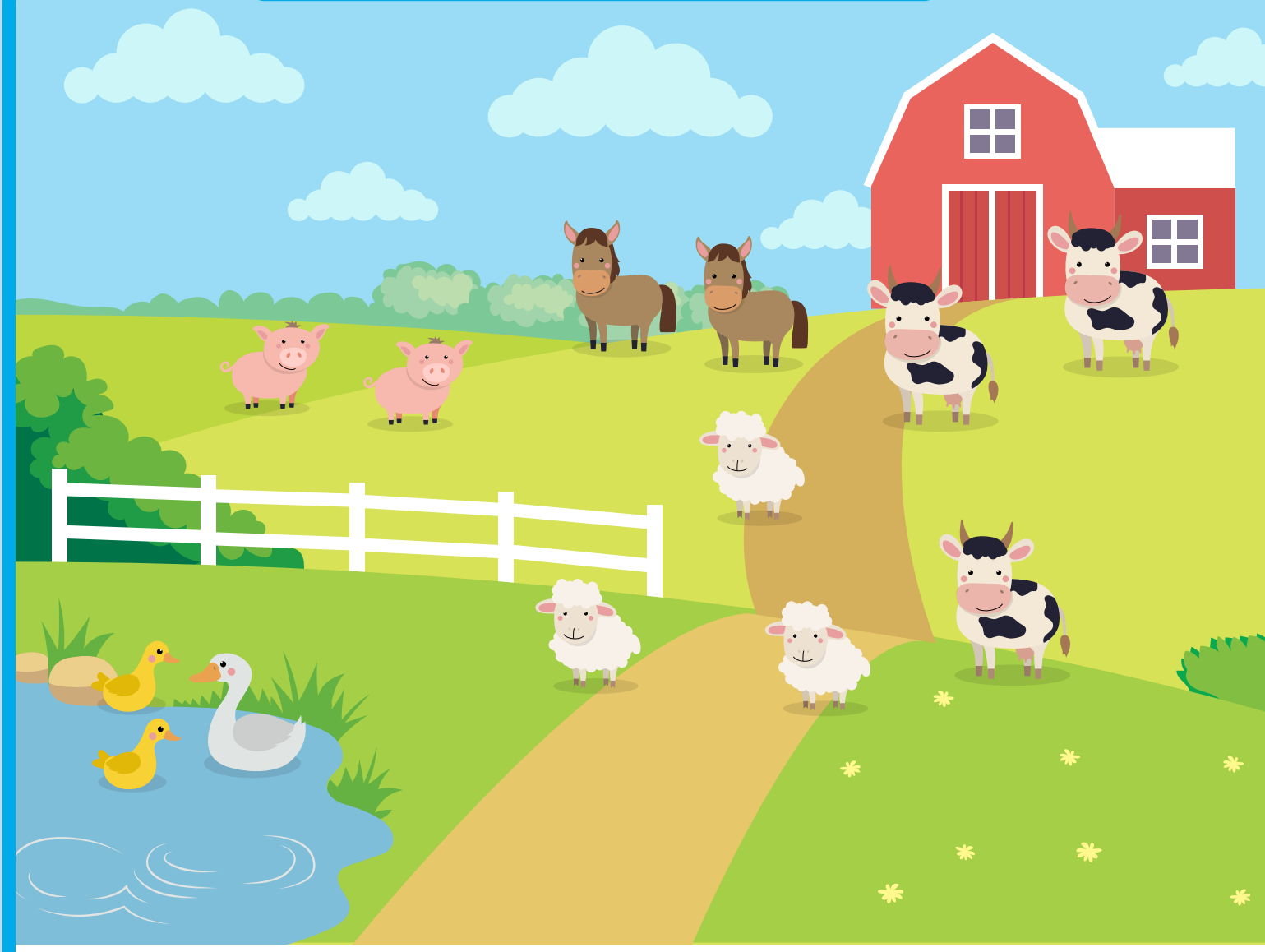

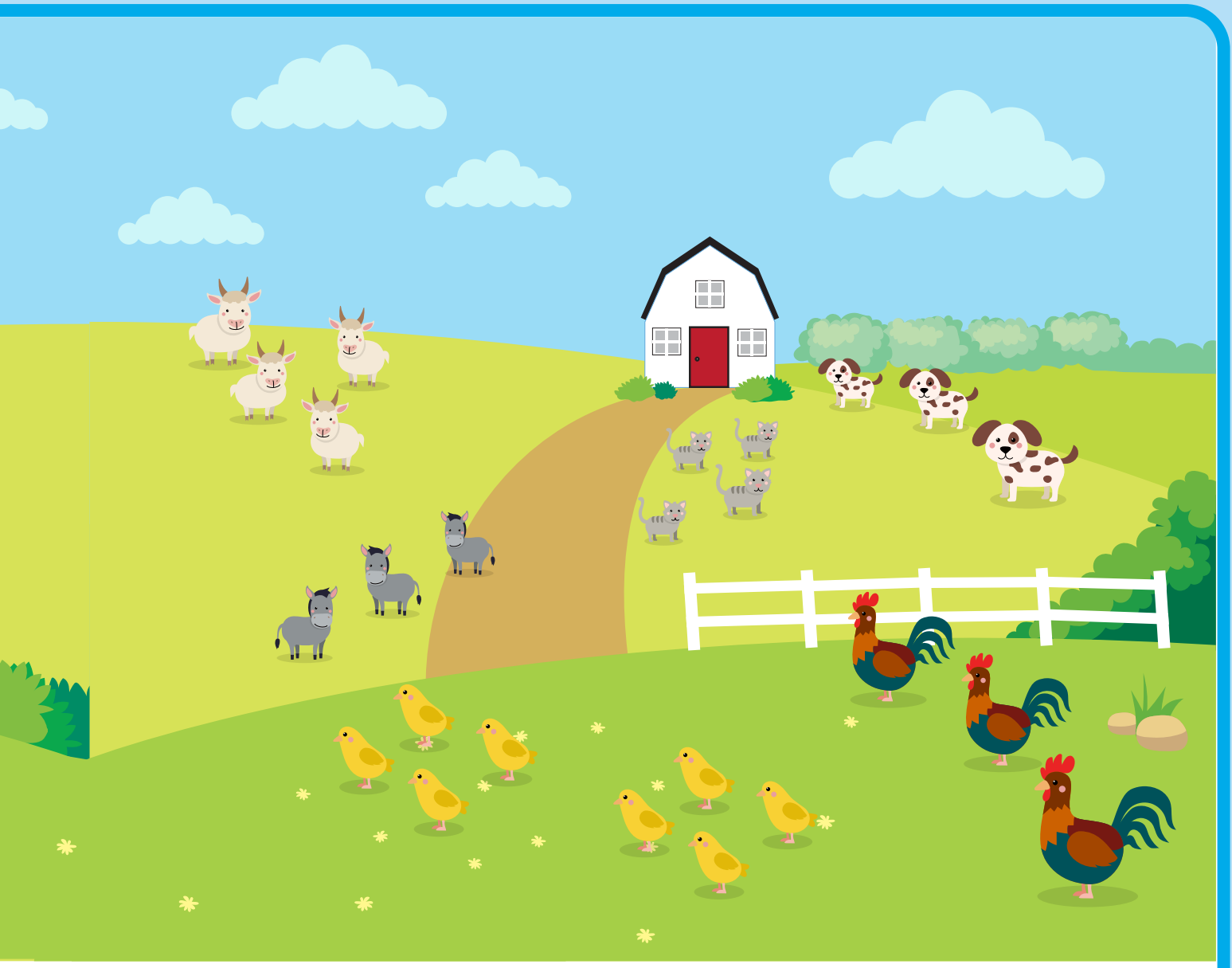

Zähle die Tiere, um die Antwort zu finden

_____Kühe

_____Schweine

_____Enten

_____Schafe

_____Pferde

_____Schwan

_____Katzen

_____Hähne

_____Hunde

_____Esel

_____Ziegen

_____Küken

Sieh dir alle Tiere an

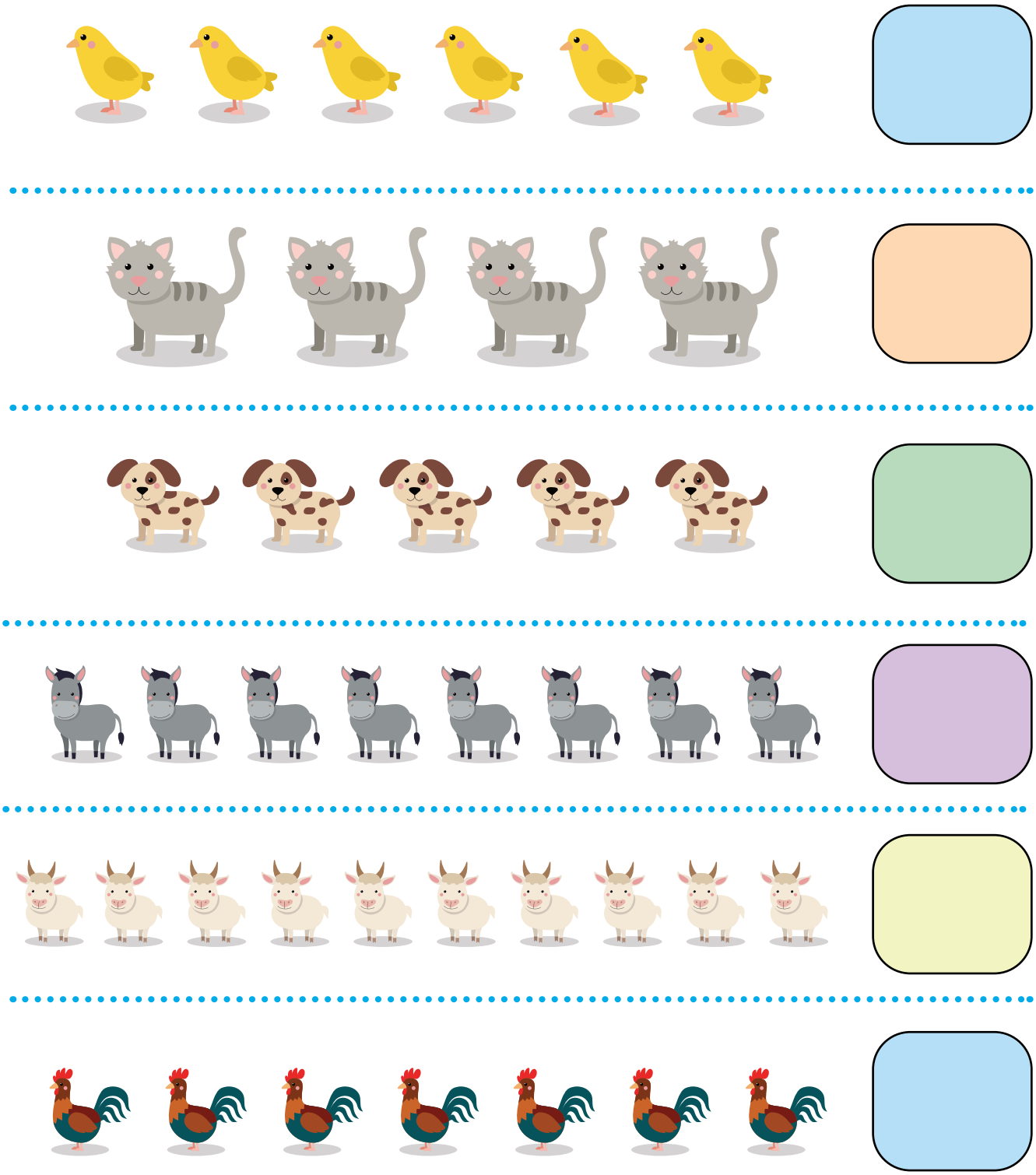

Zähle die Tiere und schreibe die Zahl in den Kasten

Auf dem Bauernhof

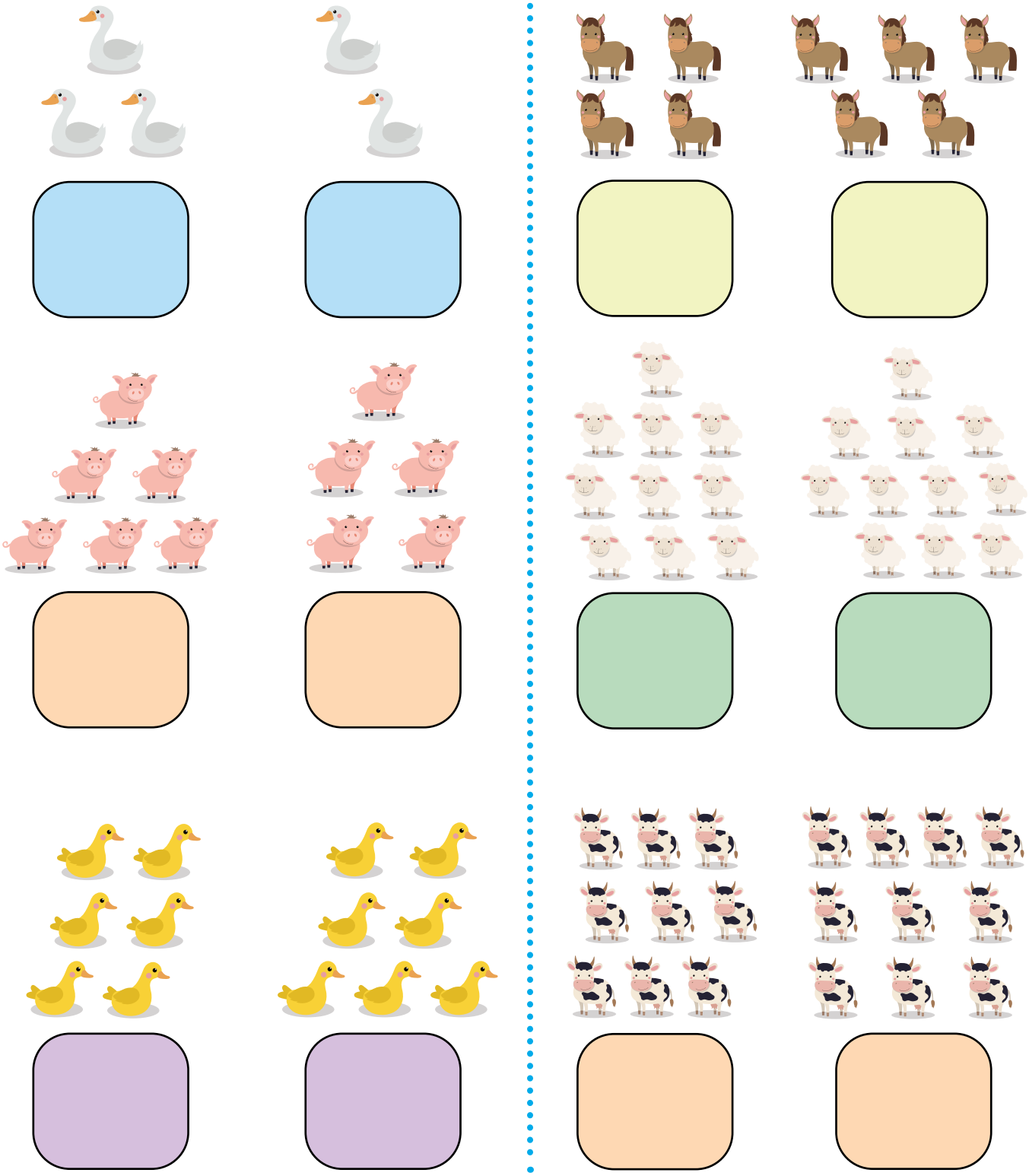

Zähle die beiden Gruppen jeder Tierart und schreibe die Zahlen auf.
Kreise die Gruppe jeder Tierart ein, die mehr Tiere enthält

Der Bauer zählt seine Tiere

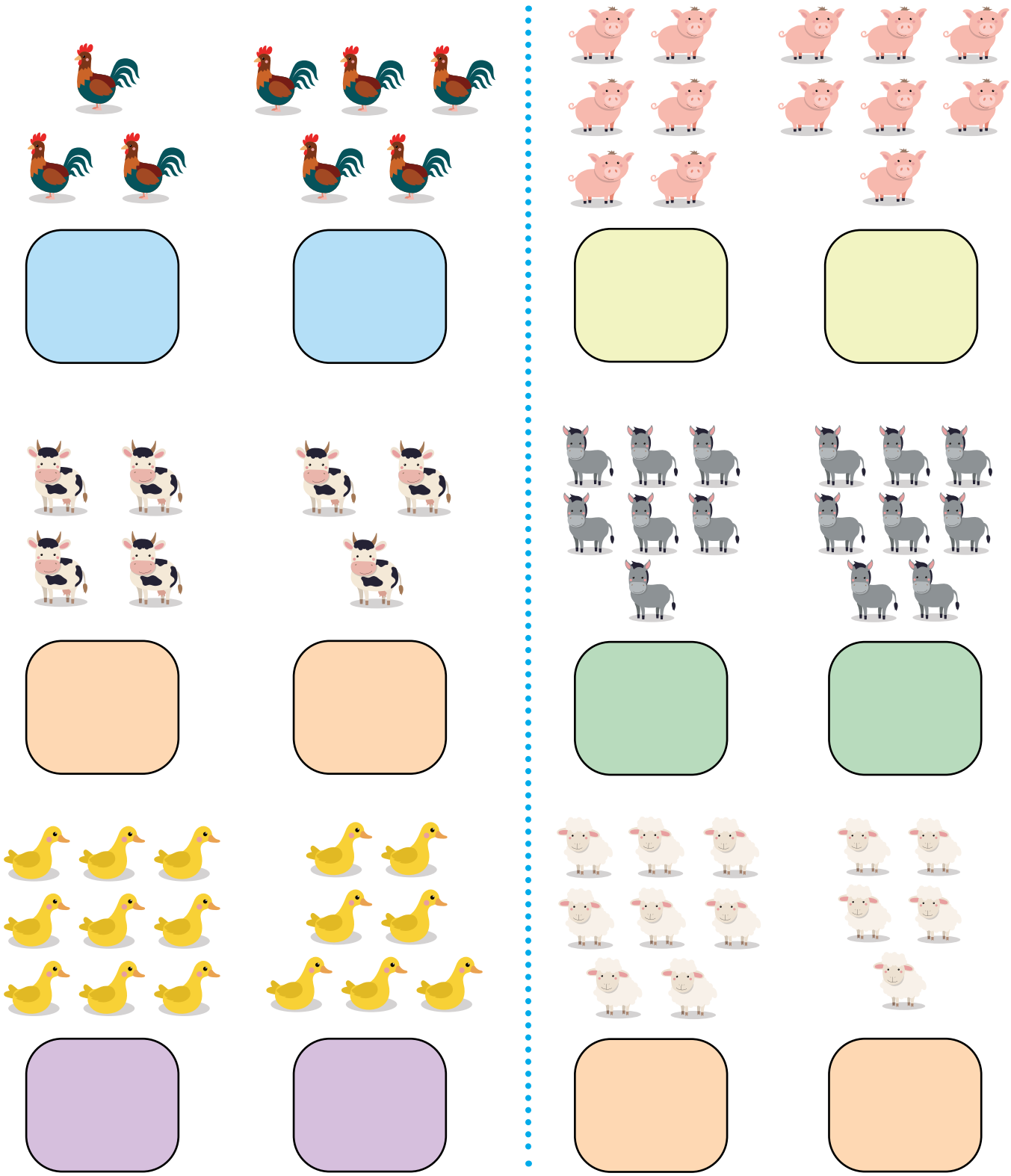

Zähle die beiden Gruppen jeder Tierart und schreibe die Zahlen auf
Kreise die Gruppe jeder Tierart ein, die weniger Tiere enthält